Name: _____ Datum: _____

Schreibe die Anzahl in die Kästchen. 012345678910 **ZR 0–10**

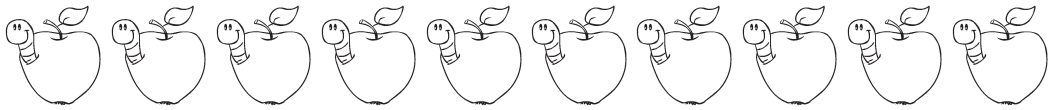	
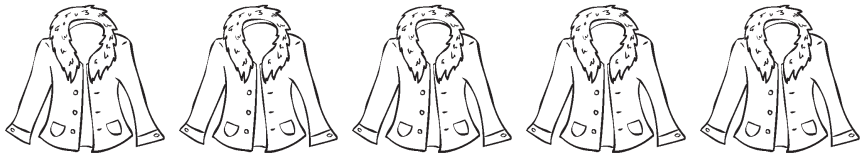	
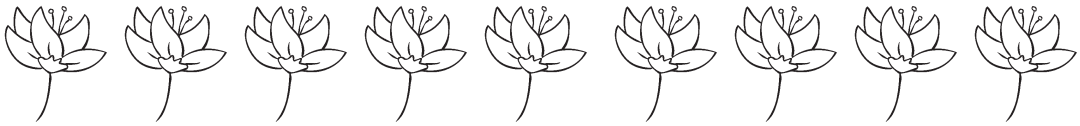	
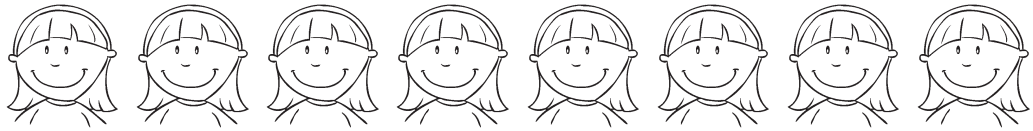	
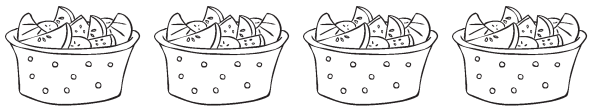	
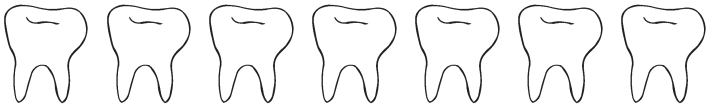	
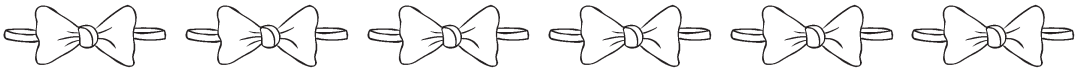	
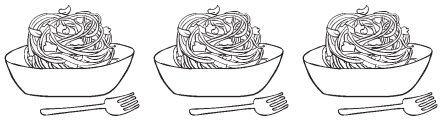	
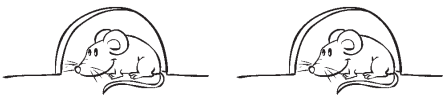	

© Persen Verlag

Name: _____ Datum: _____

Schreibe die Anzahl in die Kästchen. 0 1 2 3 4 5 6 7 8 9 10 **ZR 0–10**

●●●●● ●●●●●	
●●●●○ ○○○○○	
●●●●● ●●●○○	
●●●●● ●○○○○	
●●●○○ ○○○○○	
●●●●● ●●○○○	
●●○○○ ○○○○○	
●●●●● ○○○○○	
●●●●● ●●●●○	

© Persen Verlag

Name: _____ Datum: _____

Schreibe die Anzahl auf. 012345678910 **ZR 0–10**

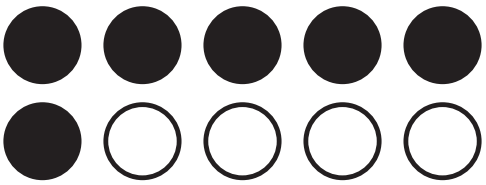

_____

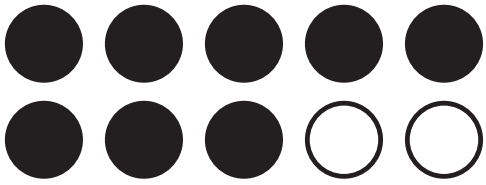

_____

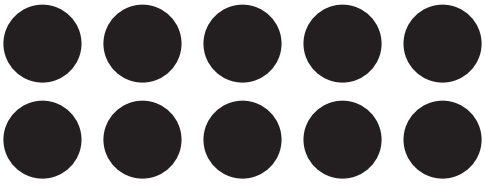

_____

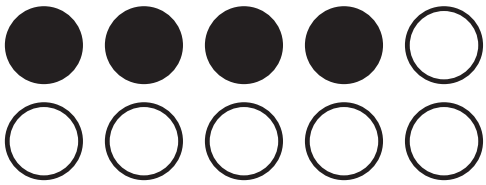

_____

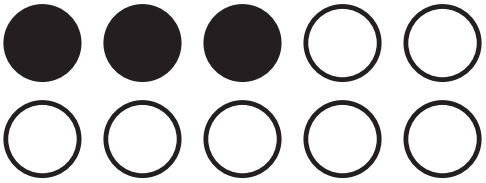

_____

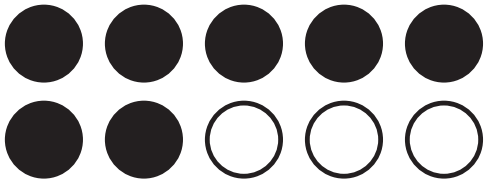

_____

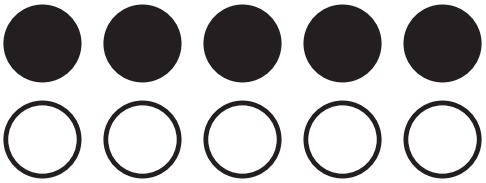

_____

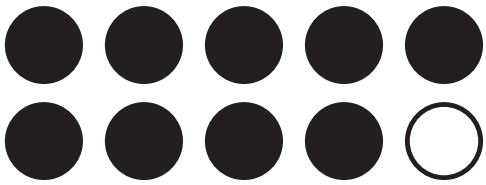

_____

© Persen Verlag

Name: _____ Datum: _____

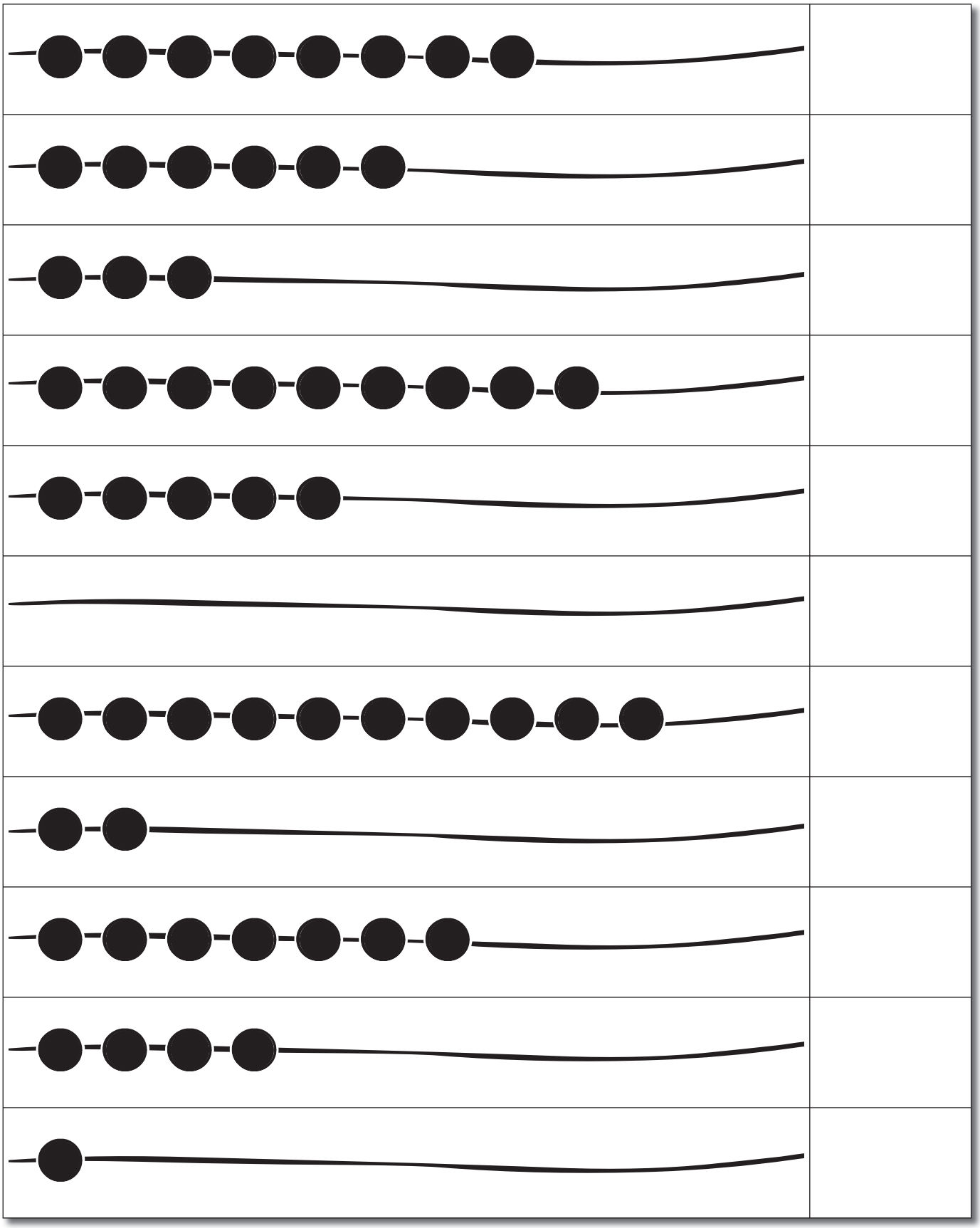

Wie viele Perlen sind auf der Schnur? 0 1 2 3 4 5 6 7 8 9 10 **ZR 0–10**

© Persen Verlag

Name: _____ Datum: _____

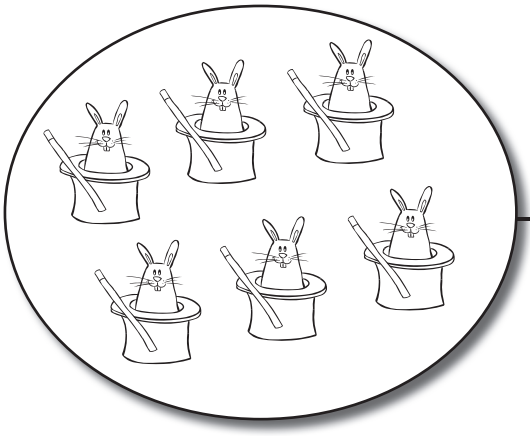

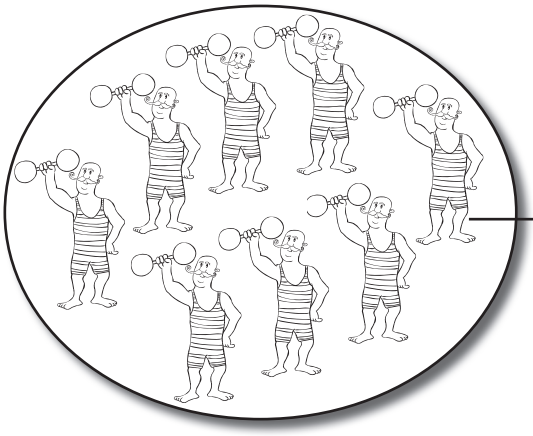

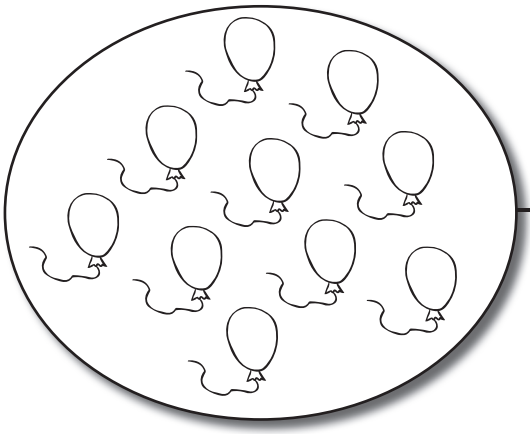

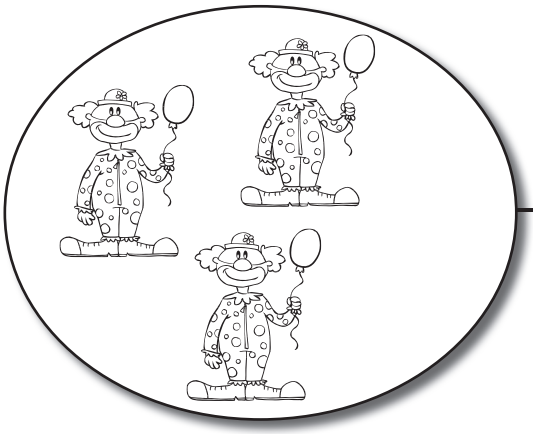

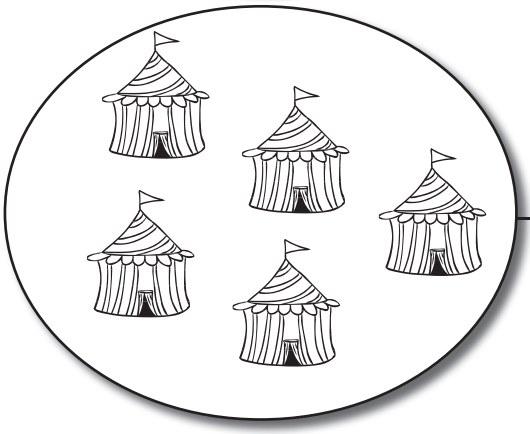

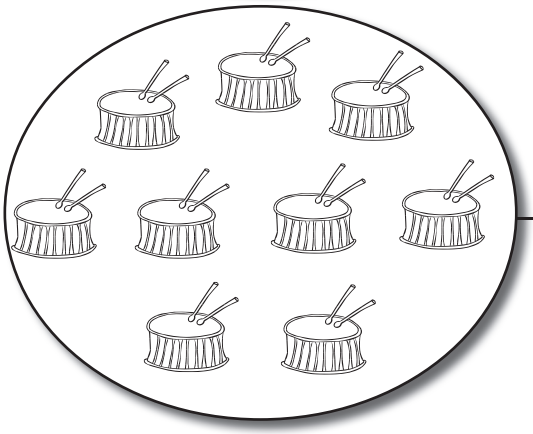

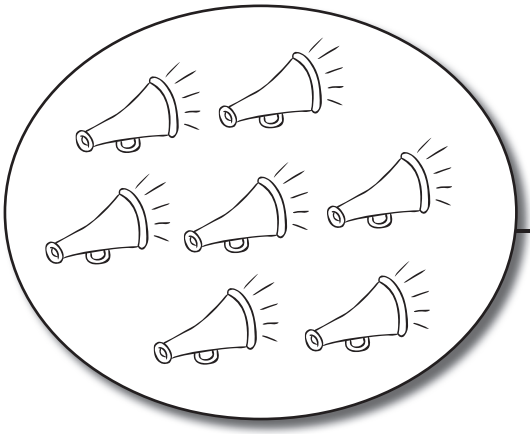

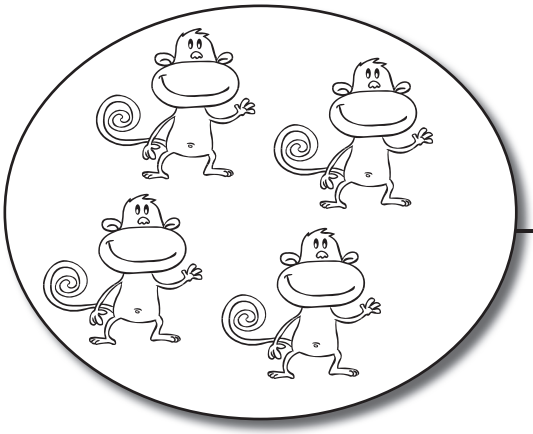

Schreibe die Anzahl in die Kästchen. 0 1 2 3 4 5 6 7 8 9 10 **ZR 0–10**

Diana Fürstner: Ziffern und Mengen im Zahlenraum bis 10
© Persen Verlag

Name: _____ Datum: _____

Male die Anzahl aus. **ZR 0–10**

○ ○ ○ ○ ○ ○ ○ ○ ○ ○	6
○ ○ ○ ○ ○ ○ ○ ○ ○ ○	2
○ ○ ○ ○ ○ ○ ○ ○ ○ ○	9
○ ○ ○ ○ ○ ○ ○ ○ ○ ○	0
○ ○ ○ ○ ○ ○ ○ ○ ○ ○	5
○ ○ ○ ○ ○ ○ ○ ○ ○ ○	8
○ ○ ○ ○ ○ ○ ○ ○ ○ ○	3
○ ○ ○ ○ ○ ○ ○ ○ ○ ○	10
○ ○ ○ ○ ○ ○ ○ ○ ○ ○	1
○ ○ ○ ○ ○ ○ ○ ○ ○ ○	4
○ ○ ○ ○ ○ ○ ○ ○ ○ ○	7

© Persen Verlag

Name: _____ Datum: _____

Male die Anzahl aus. **ZR 0–10**

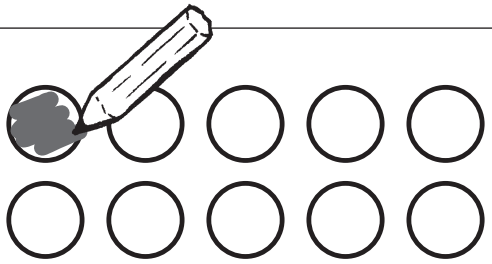 5	10
4	8
6	3
7	9

© Persen Verlag

Name: _____ Datum: _____

Male Perlen auf die Schnur. **ZR 0–10**

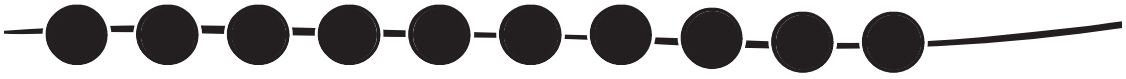	10
	8
	3
	6
	9
	1
	4
	7
	2
	10
	5

© Persen Verlag